PrimaryTools.co.uk

Ma

KEY STAGE
1

LEVEL
2

Mathematics test
2009

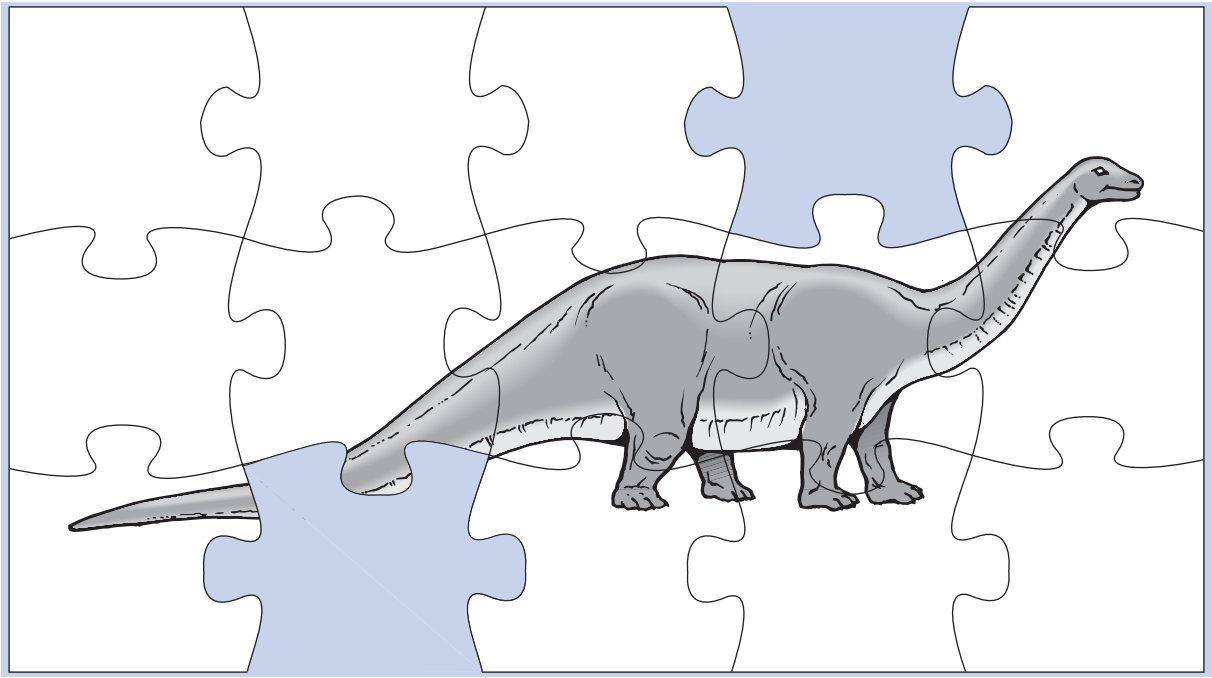

Name

Score

Level

PrimaryTools.co.uk

PrimaryTools.co.uk

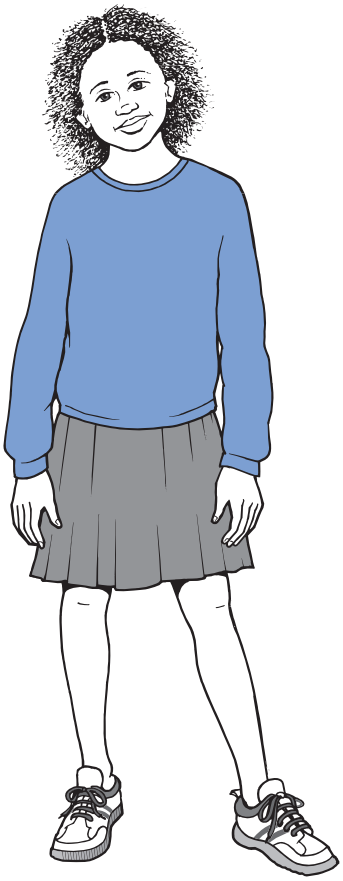

Abi

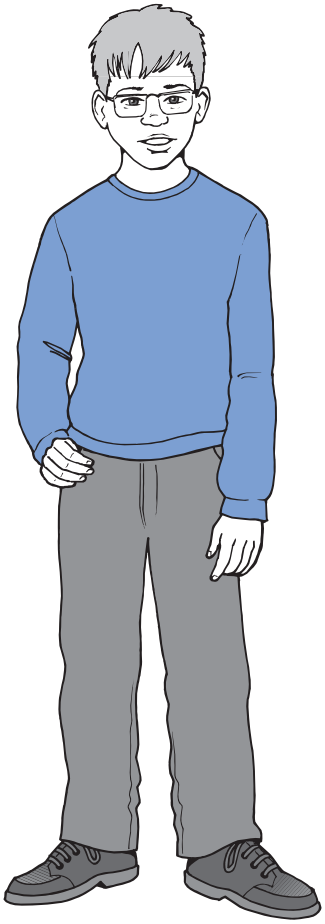

Ben

PrimaryTools.co.uk

Practice question

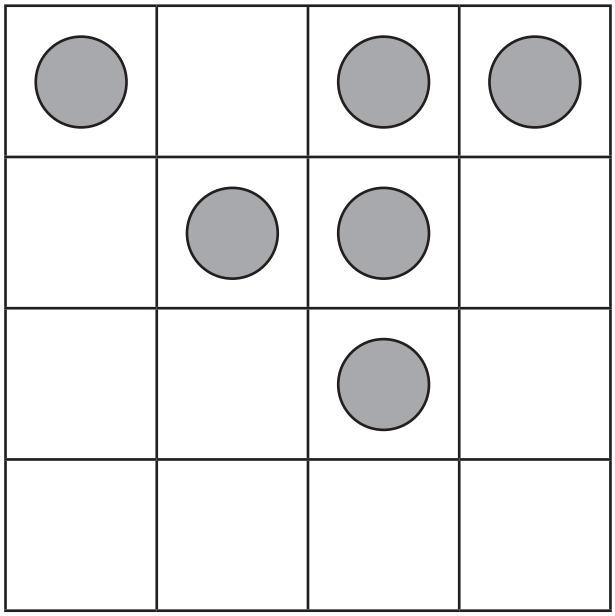

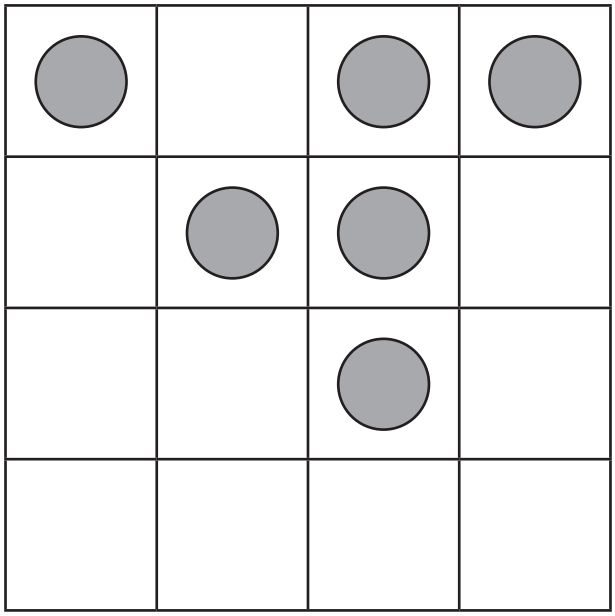

a

b

PrimaryTools.co.uk

2

3

c

4

d

5

p p p

e

Practice question

Write the answer.

5 + 6 =

6 Write the answer.

4 + 4 + 2 + 2 =

7 Write the missing number in the box.

$$32 + \square = 42$$

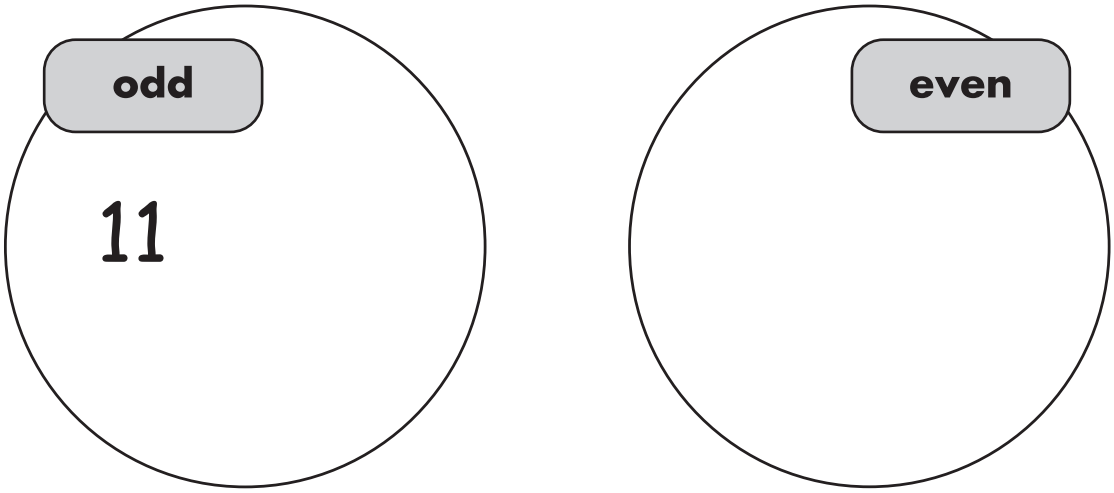

8 Here are some numbers.

15 18 14 ~~11~~

Write these numbers in the correct set.

One is done for you.

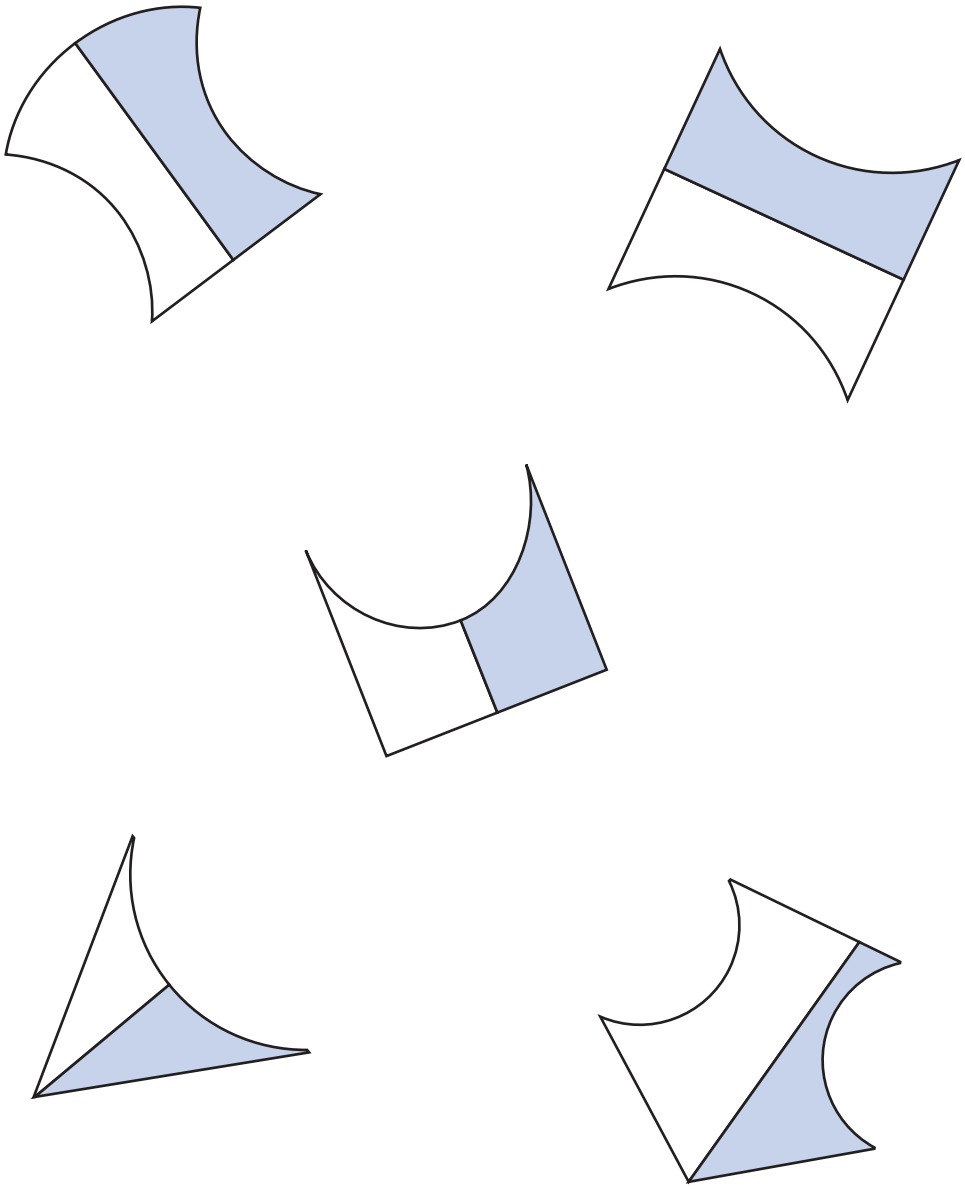

9 One shape is **less than half** blue.

Tick (✓) it.

PrimaryTools.co.uk

PrimaryTools.co.uk

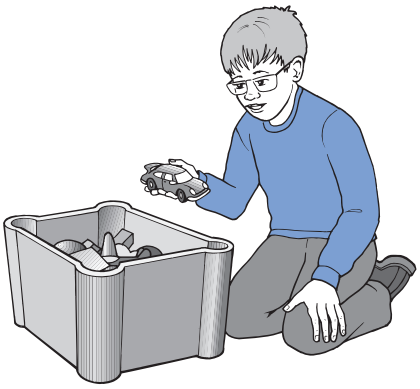

10 Ben has **4** red cars,

8 green cars and

3 yellow cars.

Write a sum to work out how many cars he has altogether.

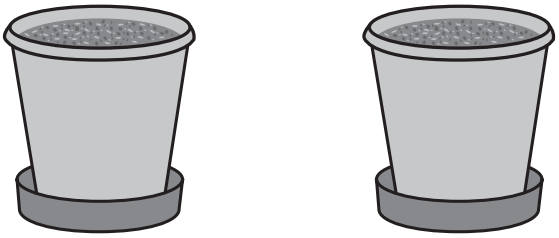

11 Abi has **2** pots.

She plants **7** seeds in each pot.

How many seeds does she plant altogether? seeds

PrimaryTools.co.uk

PrimaryTools.co.uk

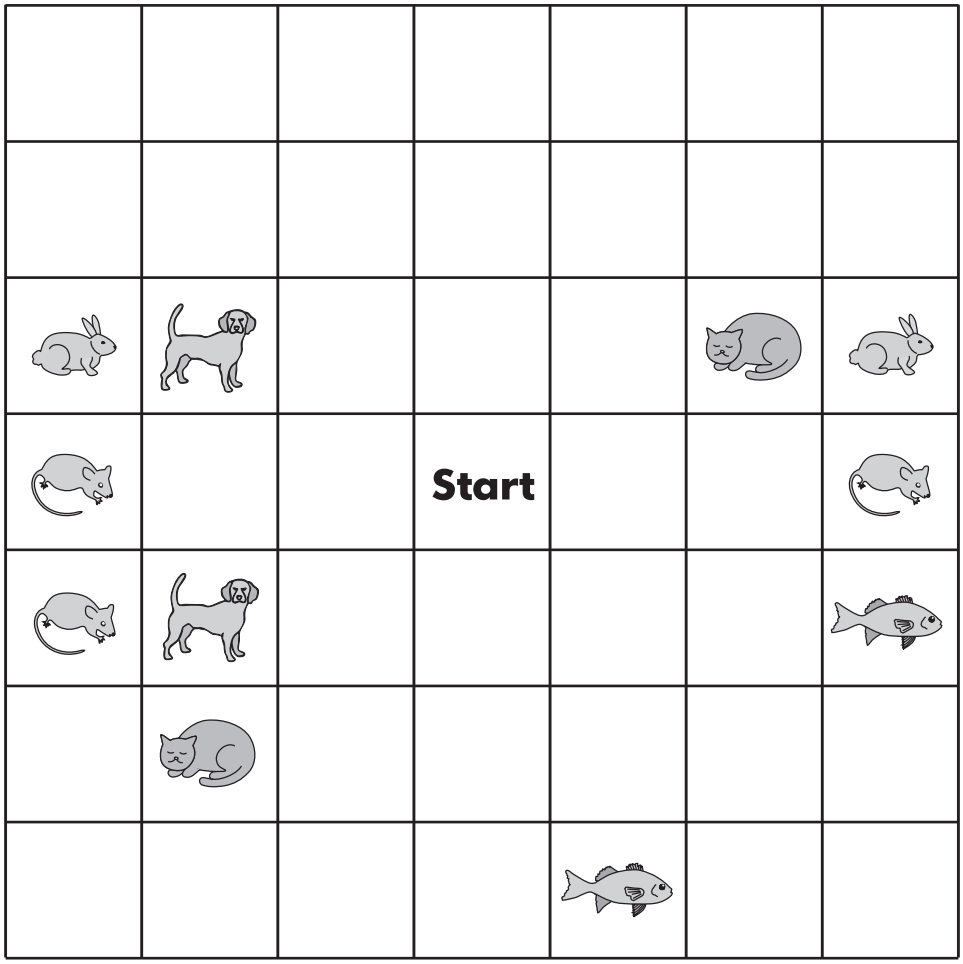

12 Put your finger on **Start**.

Move your finger **up 1** square then **across 3** squares.

Tick (✓) the animal your finger stops on.

PrimaryTools.co.uk

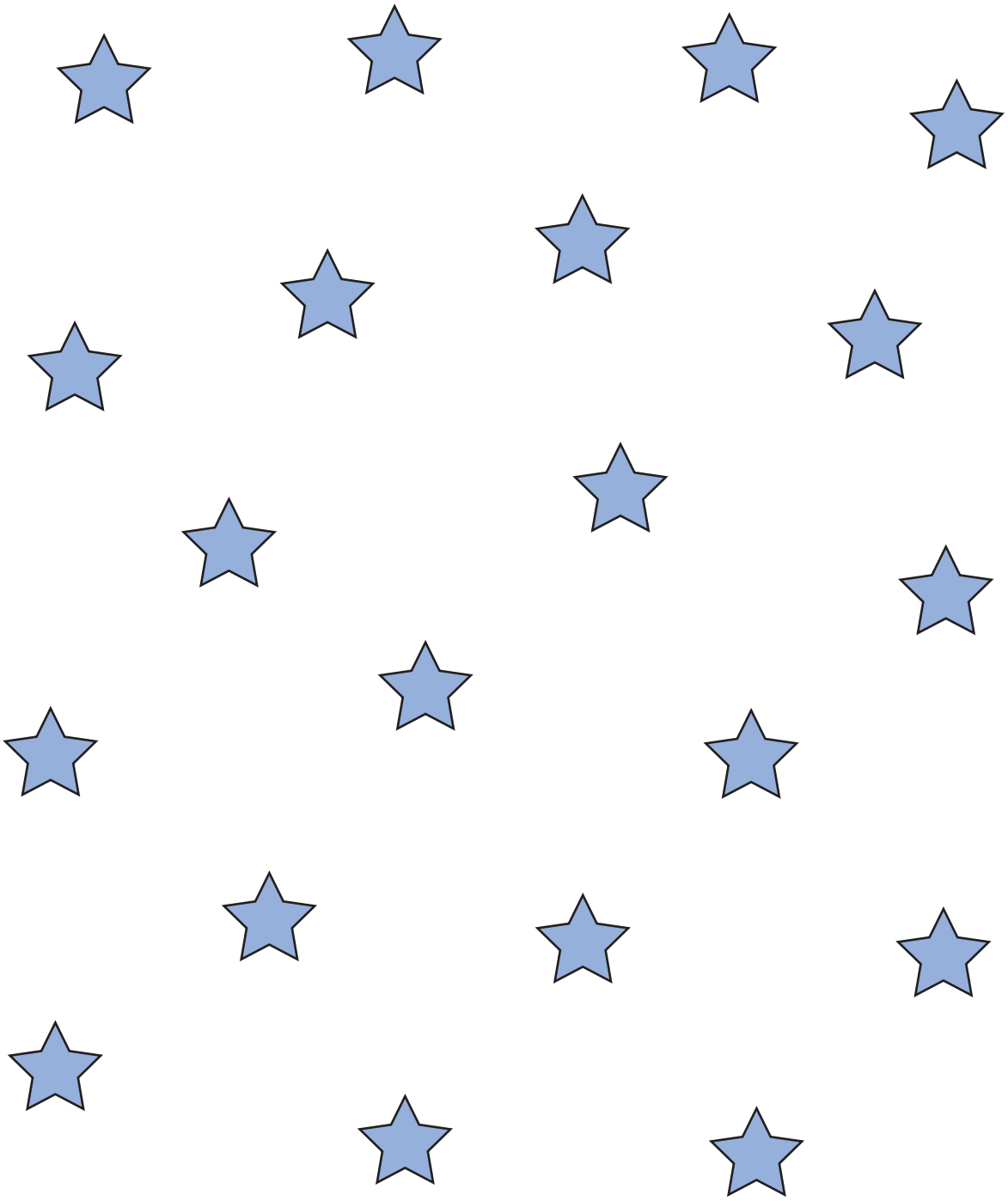

13 Look at the stars.

How many **sets of 5 stars** can you make?

sets

PrimaryTools.co.uk

PrimaryTools.co.uk

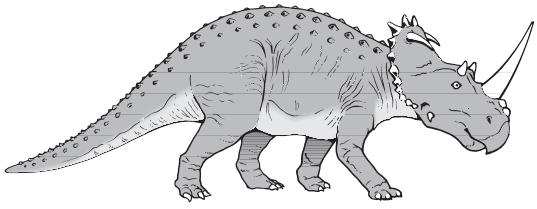

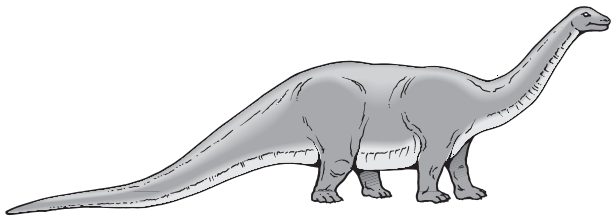

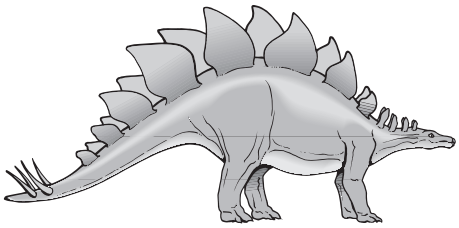

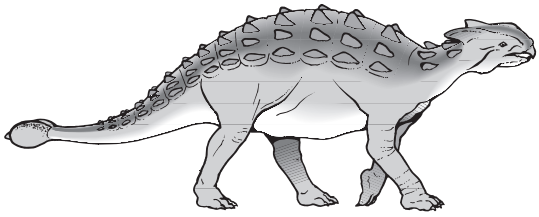

14 The lines show the lengths of some models.

Two of these models are the **same length**.

Use a ruler to find them.

Tick (✓) them.

PrimaryTools.co.uk

PrimaryTools.co.uk

15 Write the answer.

$$54 + 19 =$$

16 Write numbers in the boxes to make these correct.

One is done for you.

37 is more than [25]

37 is between [ ] and [ ]

37 has [ ] tens

PrimaryTools.co.uk

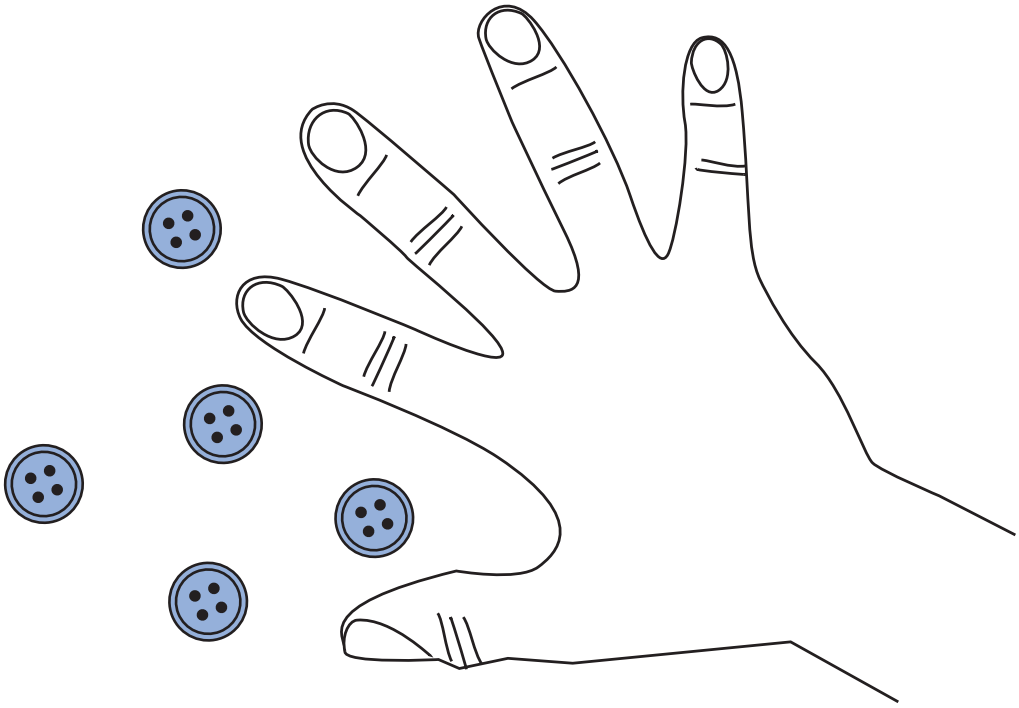

17 Ben puts **15** buttons on a table.

He hides some of them under his hand.

How many buttons is Ben hiding?

buttons

PrimaryTools.co.uk

PrimaryTools.co.uk

18

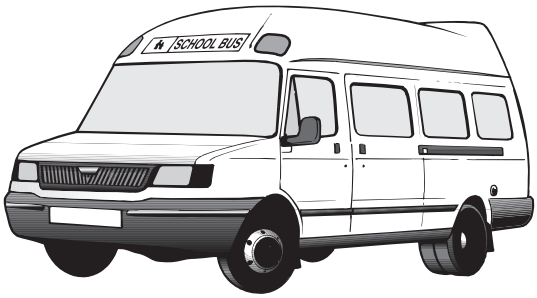

12 children are on a bus.

8 children get **off** the bus.

Then **4** more children get **off** the bus.

Tick (✓) the number of children left on the bus.

8 2 0

1 4

PrimaryTools.co.uk

PrimaryTools.co.uk

19 Ben made a graph.

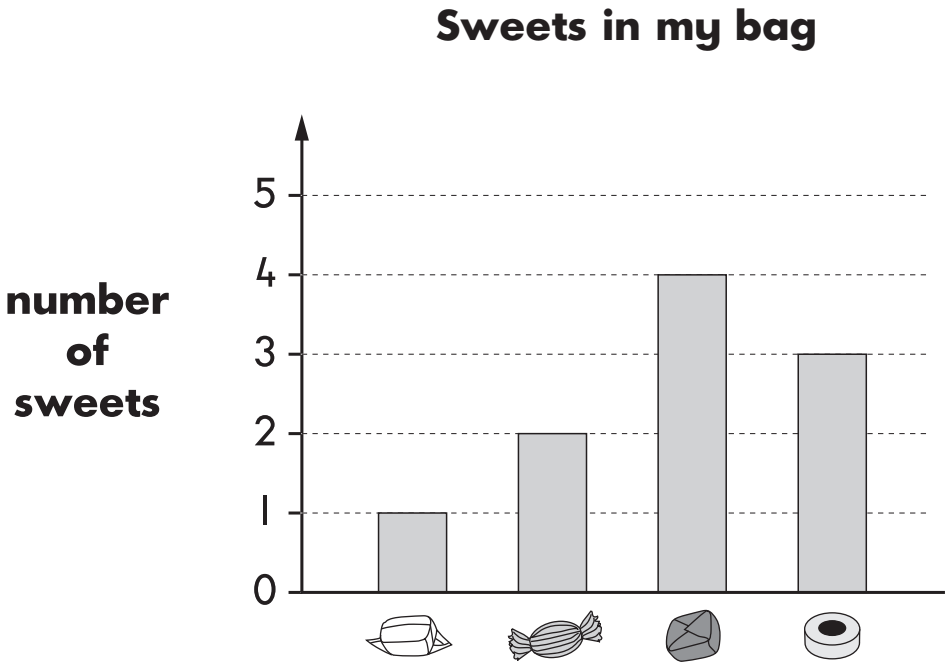

Tick (✓) the bag that shows Ben's sweets.

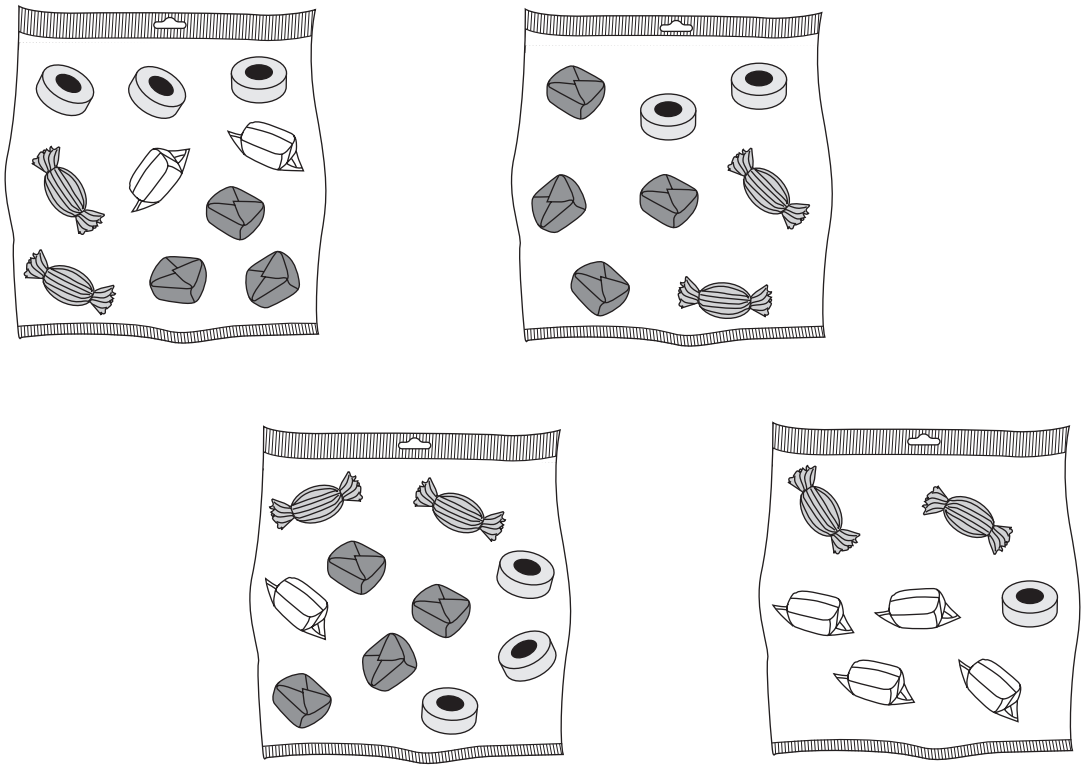

PrimaryTools.co.uk

PrimaryTools.co.uk

20

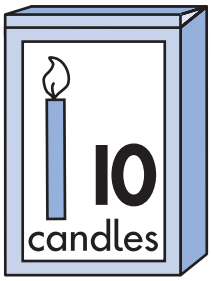

There are **10** candles in a packet.

Abi needs **50** candles.

How many **packets** does Abi need altogether? packets

21 Write the correct numbers in the boxes.

Half of **12** is

Double 12 is

PrimaryTools.co.uk

22 Look at the number sentences.

Use 46 and 54 each time to make these correct.

8 + ☐ = ☐

☐ + 8 = ☐

☐ − 8 = ☐

☐ − ☐ = 8

PrimaryTools.co.uk

PrimaryTools.co.uk

23 **Two** of these sentences are correct.

Tick (✓) them.

A cube has **curved faces**.

A cube has **6 faces**.

A cube has **more than 6 corners**.

A cube has **fewer than 6 edges**.

PrimaryTools.co.uk

PrimaryTools.co.uk

24 Ben works out the answer to this

$$57 - 16 =$$

Ben gets the answer **14**

Ben's answer is **wrong**.

Show Ben how to work out the **correct** answer in the box.

PrimaryTools.co.uk

PrimaryTools.co.uk

25 Look at this table.

object	length
ruler	30cm
paintbrush	19cm
book	24cm
pencil	15cm
crayon	12cm

a Which object is **half** the length of the ruler?

b The ruler is **longer than** the crayon.

How much longer? cm

PrimaryTools.co.uk

26

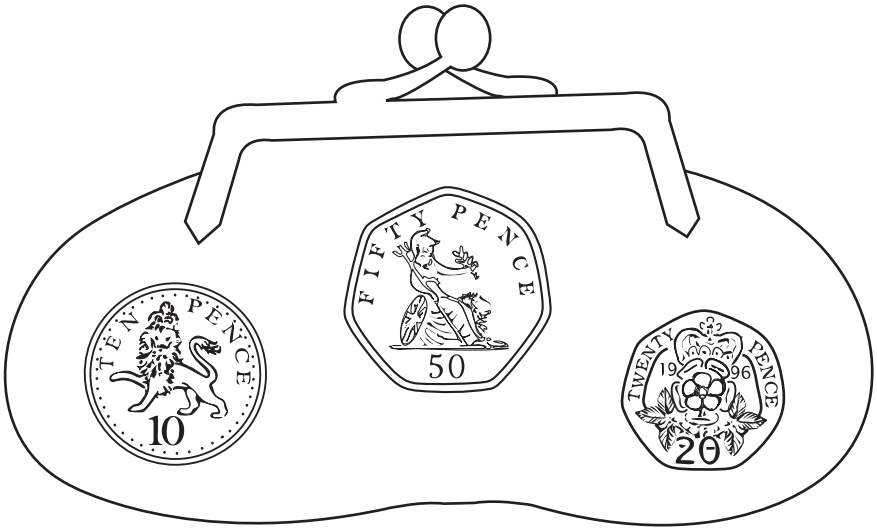

Abi had **80p** in her purse.

Then she lost **one** of the coins.

How much **altogether** could be left in her purse now?

Write **all** the different amounts.

p

p

p

PrimaryTools.co.uk

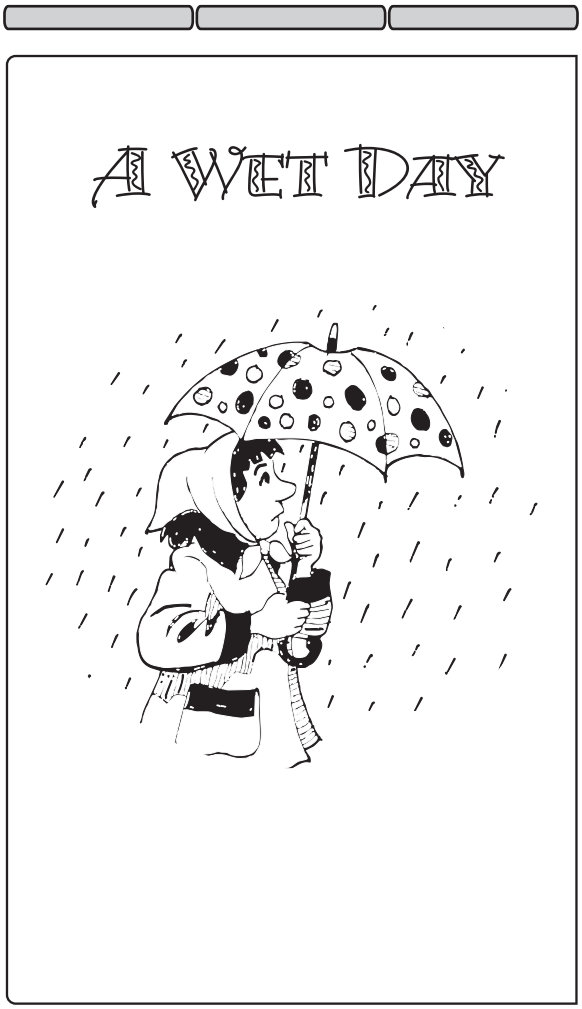

27 Three sticks fit along one side of this book.

Estimate how many sticks fit around **all four sides** of the book.

sticks

PrimaryTools.co.uk

PrimaryTools.co.uk

© Qualifications and Curriculum Authority 2009

STA/13/6065/e

PrimaryTools.co.uk